WB: 3/6/24

Year 2 Weekly Maths Challenge

Last term

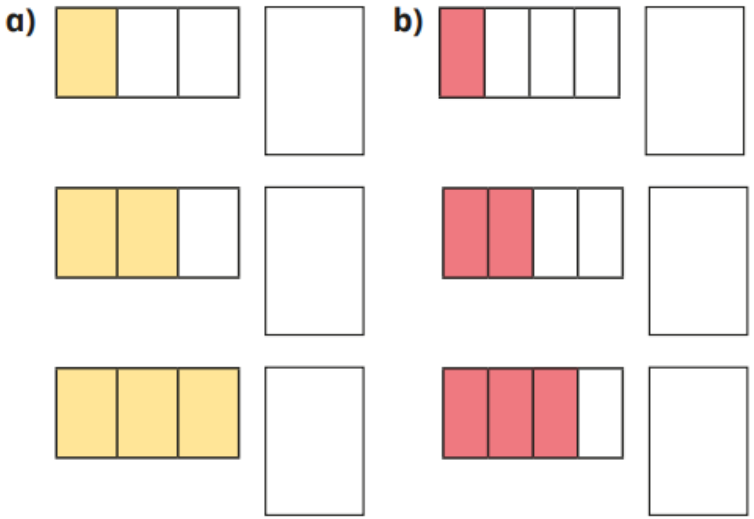

What fraction of each shape is shaded?

Previous learning

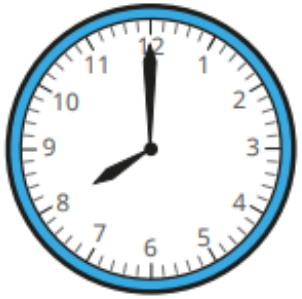

How many times in one day does a clock show this time?

Tick the correct answer.

1 time	2 times
3 times	8 times

We are currently learning

Draw tally marks to show each number.

a) 5

b) 10

c) 4

d) 16

We are learning next

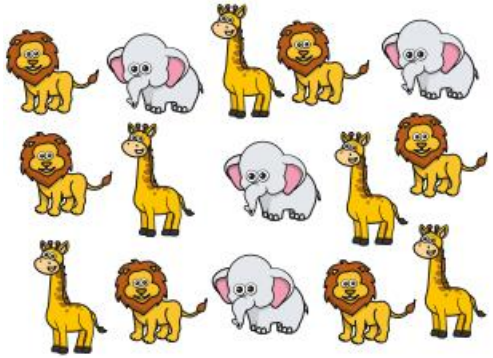

Complete the pictogram

Key

= 1 animal

Animal	Number of animals
lion	
elephant	
giraffe	