WB: 27/11/23

Year 2 weekly maths challenge

Autumn 2

Previous term

Complete the number lines.

a)

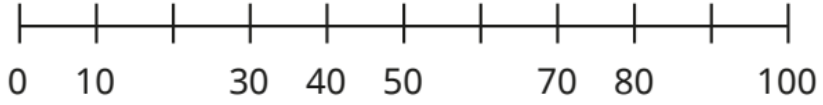

b)

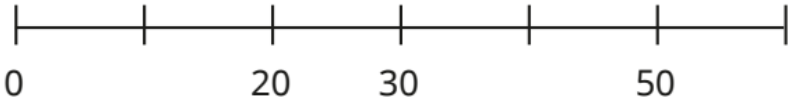

c)

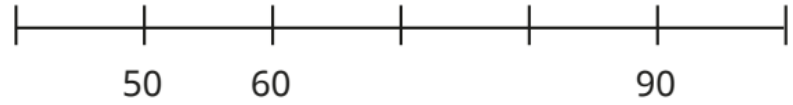

Previous learning

Work out the missing parts.

a)

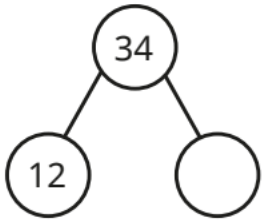

c)

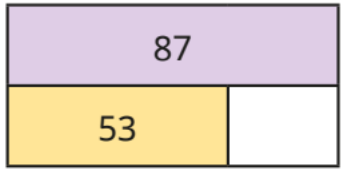

We are currently learning...

Complete the bar models.

a)

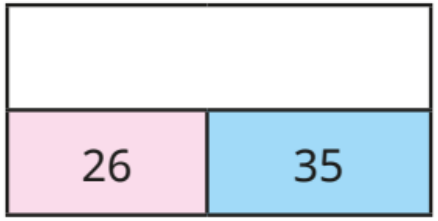

c)

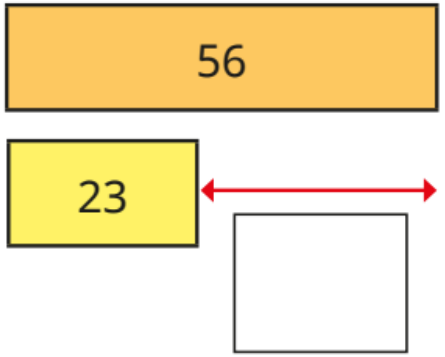

We are learning next...

Work out the missing numbers.

a)

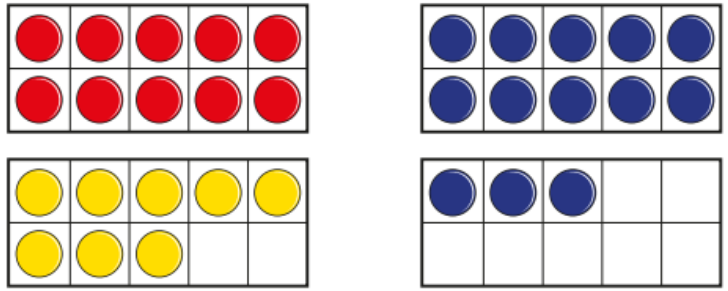

10 + 8 = 13 + ☐