WB: 8/7/24

# Year 4 Weekly Maths Challenge

## Last term

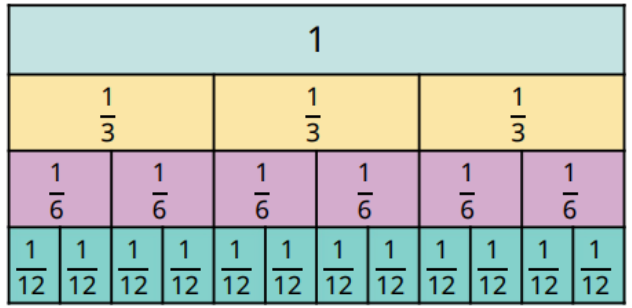

Complete the equivalent fractions.
Use the fraction wall to help you.

$\frac{1}{3} = \frac{\square}{6} = \frac{\square}{12}$

$1 = \frac{\square}{12} = \frac{\square}{6} = \frac{\square}{3}$

## Previous learning

Match the 12-hour clock times to the 24-hour clock times.

| | |
|---|---|
| 7:30 am | 19:30 |
| 7:30 pm | 21:30 |
| 9:30 am | 09:30 |
| 9:30 pm | 11:30 |
| 11:30 am | 07:30 |

## We are currently learning

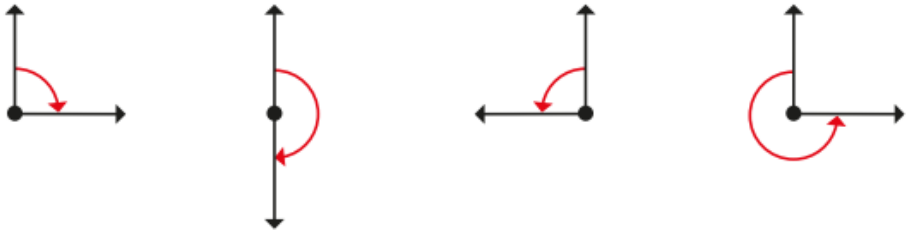

Match the turns to the labels.

half turn clockwise | quarter turn anticlockwise | quarter turn clockwise | three-quarter turn anticlockwise

## We are learning next

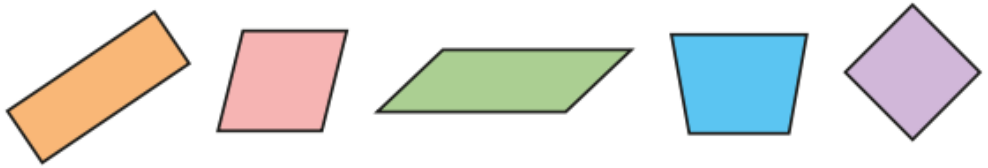

Use the word bank to label each quadrilateral.

trapezium | square | rhombus | rectangle | parallelogram

Describe the properties of each shape.